9

LES NOMBRES JUSQU'À 10

1 **Complète** les files numériques.

0	1	2	3	4	5	6	7	8	9	10

0	1	2	3	4	5	6	7	8	9	10

2 **Entoure** sur chaque file numérique le nombre de formes.

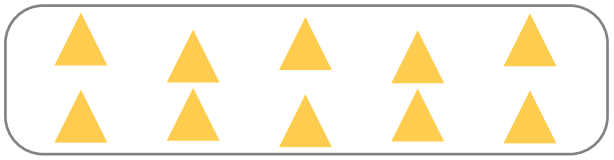

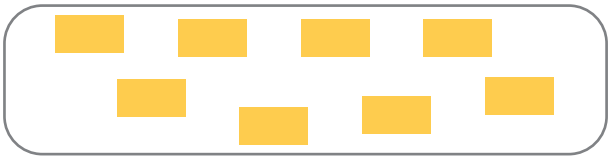

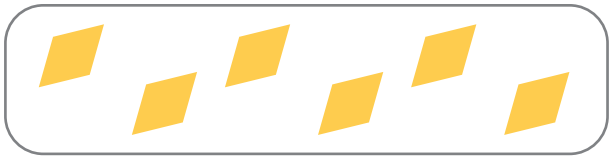

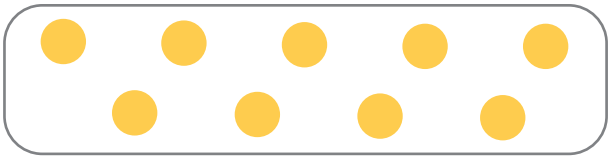

1	2	3	4	5	6	7	8	9	10

1	2	3	4	5	6	7	8	9	10

1	2	3	4	5	6	7	8	9	10

1	2	3	4	5	6	7	8	9	10

3 **Écris** le nombre de formes.

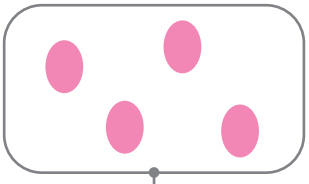

4

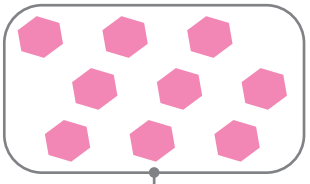

9

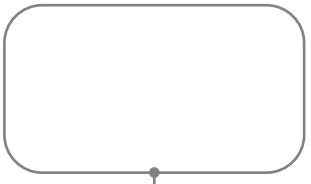

0

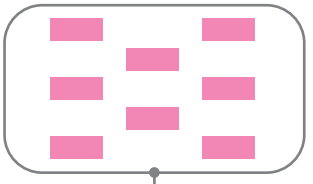

8

4 **Dessine** le nombre de jetons demandé.

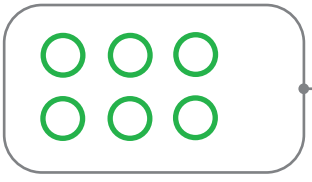

6

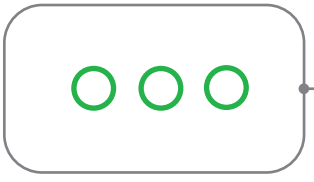

3

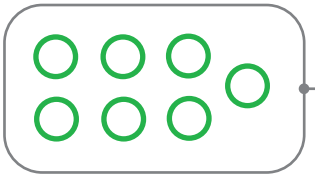

7

9

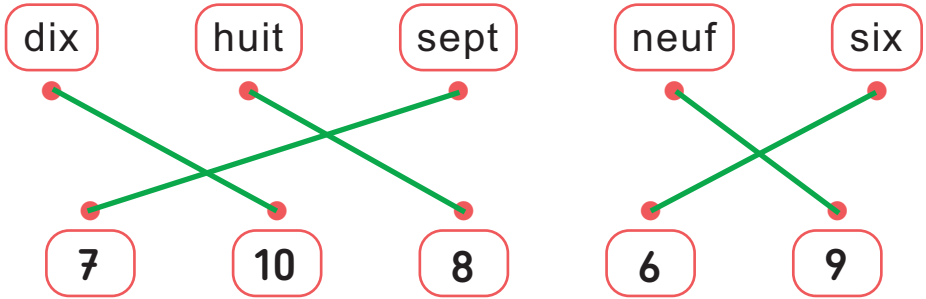

Relie.